Aufgaben zur Quadratpyramide

	a	h	h_s	s	d
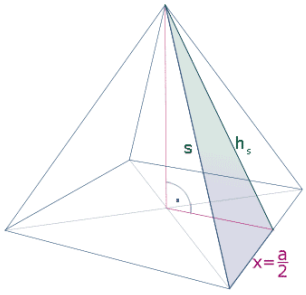	7 cm	12 cm			
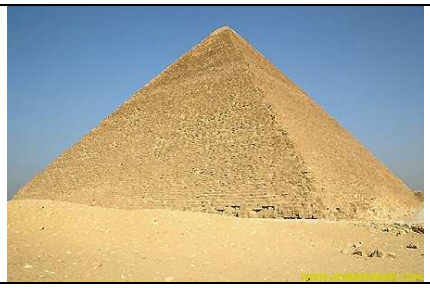		140 m	180 m		
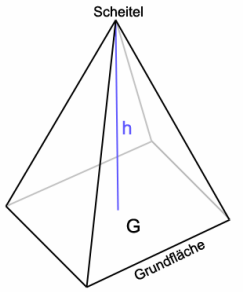	2.5 cm			4.5 cm	
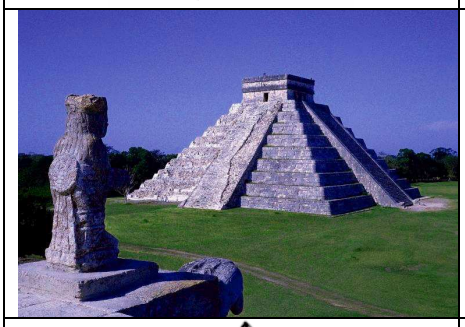				30 m	50 m
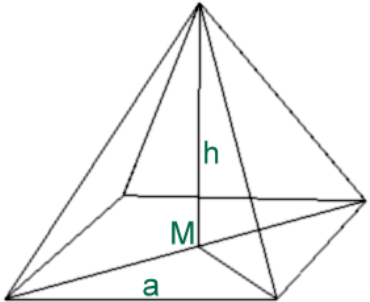	7.5 cm		12 cm		
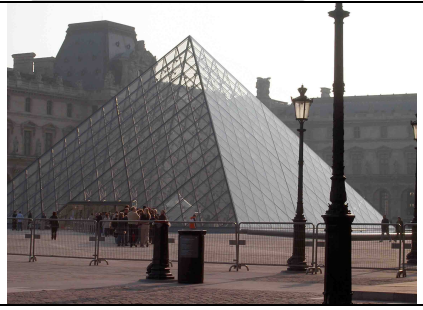		21.65 m		32.90 m	

© M. Kunz